Spelling Numbers in the Hundreds

358	
175	
618	
802	
391	
465	
	eight hundred and twelve
	five hundred and ninety-three
	seven hundred and twenty-six
	nine hundred and thirty-seven

Spelling Numbers in the Hundreds

358	three hundred and fifty-eight
175	one hundred and seventy-five
618	six hundred and eighteen
802	eight hundred and two
391	three hundred and ninety-one
465	four hundred and sixty-five
812	eight hundred and twelve
593	five hundred and ninety-three
726	seven hundred and twenty-six
937	nine hundred and thirty-seven

Spelling Numbers in the Thousands

7581	
1568	
2811	
4040	
8103	
9001	
	three thousand two hundred and fifty-nine
	five thousand nine hundred and thirteen
	eight thousand seven hundred
	six thousand three hundred and seventy-five

Spelling Numbers in the Thousands

7581	seven thousand five hundred and eighty-one
1568	one thousand five hundred and sixty-eight
2811	two thousand eight hundred and eleven
4040	four thousand and forty
8103	eight thousand one hundred and three
9001	nine thousand and one
3259	three thousand two hundred and fifty-nine
5913	five thousand nine hundred and thirteen
8700	eight thousand seven hundred
6375	six thousand three hundred and seventy-five

Spelling Fractions

Write the names of the fractions that are shown

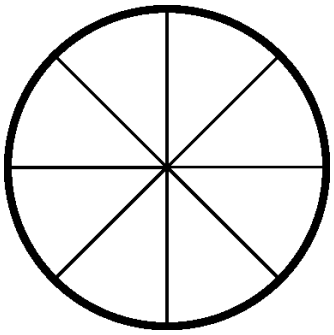	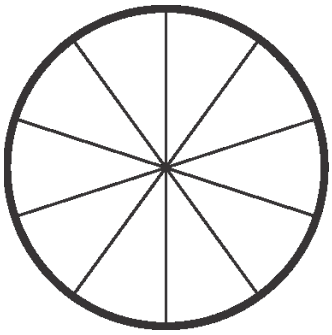	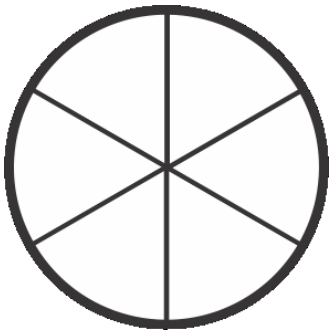

Draw lines on these circles to show the named fractions

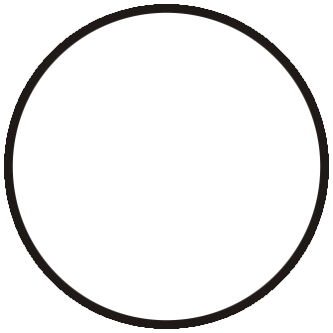	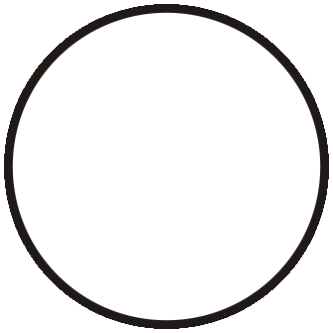	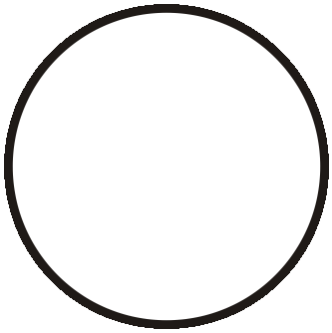
quarters	thirds	halves

Spelling Fractions

Write the names of the fractions that are shown

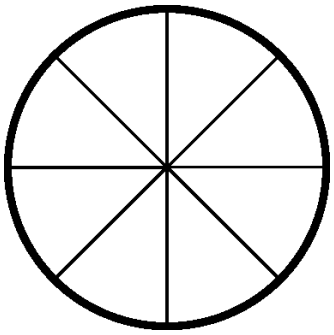	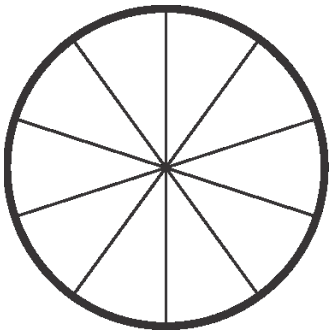	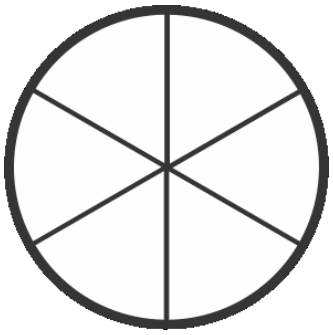
eighths	tenths	sixths

Draw lines on these circles to show the named fractions

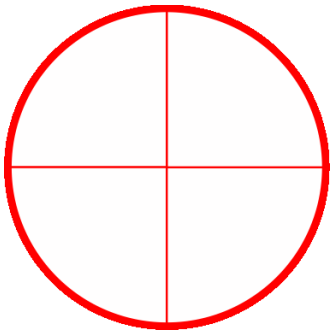	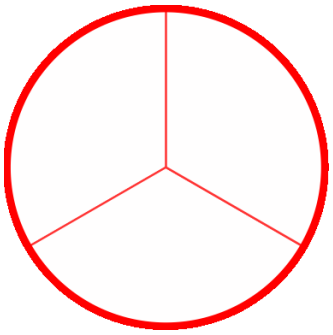	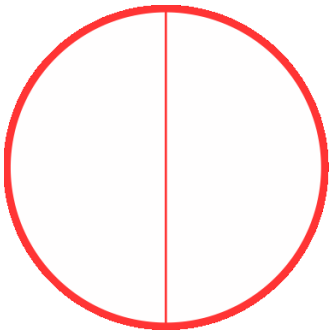
quarters	thirds	halves

Spelling Fractions

Complete the table

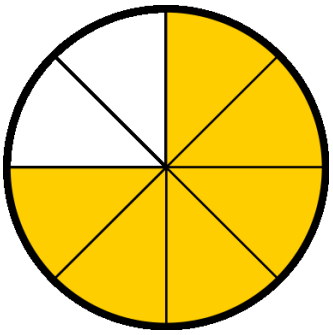	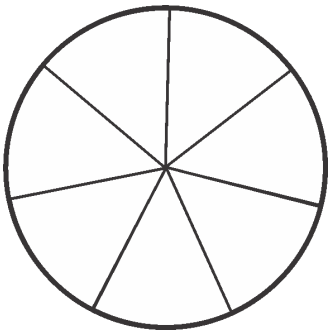	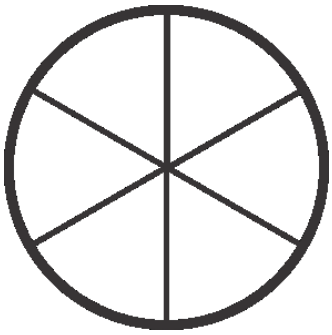
		two sixths
	$\frac{5}{7}$	

Shade the fractions below and complete the table

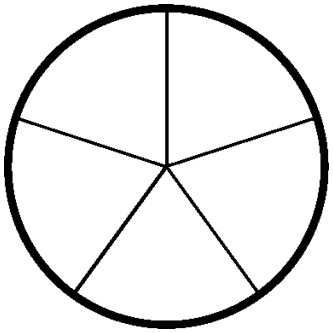	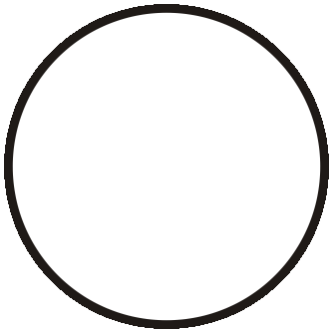	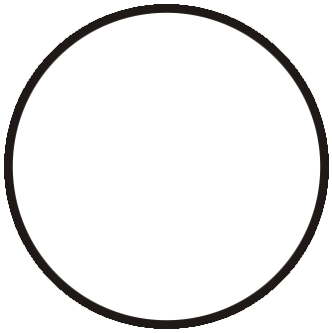
four fifths		one quarter
	$\frac{3}{3}$	

Spelling Fractions

Complete the table

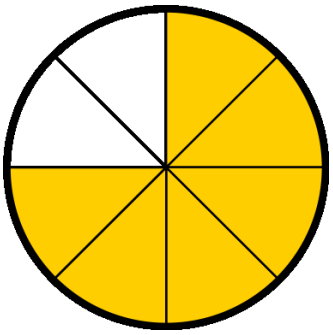	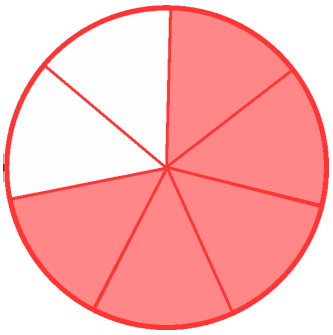	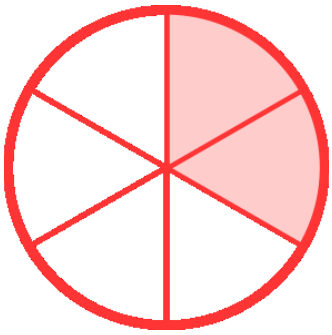
six eighths	five sevenths	two sixths
$\frac{6}{8}$	$\frac{5}{7}$	$\frac{2}{6}$

Shade the fractions below and complete the table

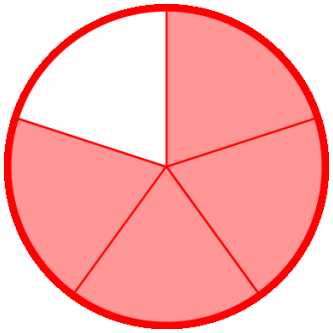	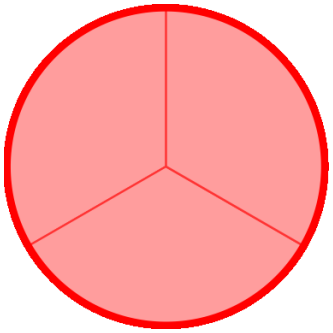	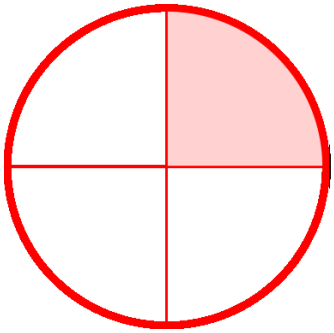
four fifths	three thirds	one quarter
$\frac{4}{5}$	$\frac{3}{3}$	$\frac{1}{4}$