PROFESSOR PETE'S CLASSROOM

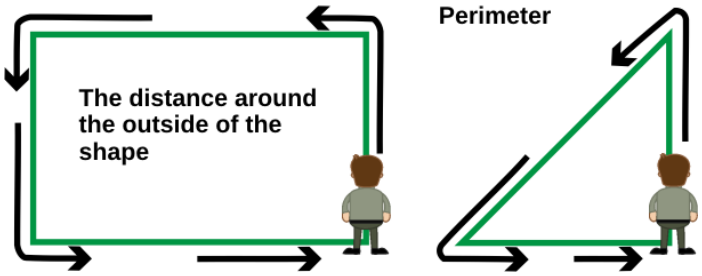

Find the perimeter. Be careful to use the correct units in your answer.

1)

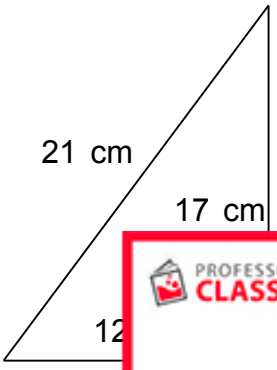

2)

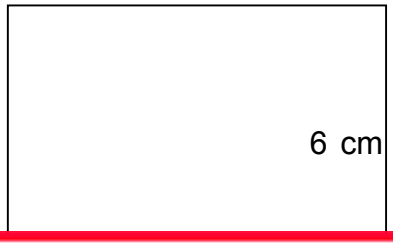

3)

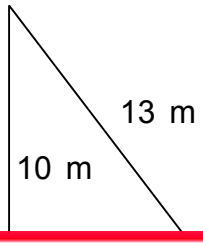

4)

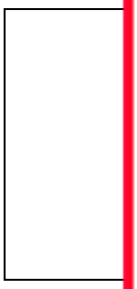

PROFESSOR PETE'S CLASSROOM

This is a

PREVIEW

Subscribe today for a whole year's access to ALL our worksheets and videos!

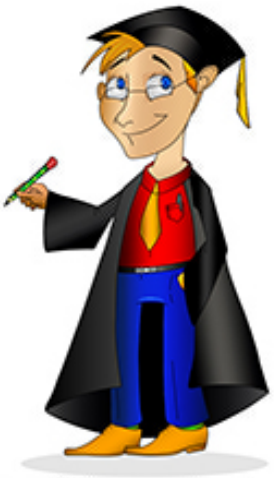

Already a subscriber? Log in to download the full version of this worksheet.

7)

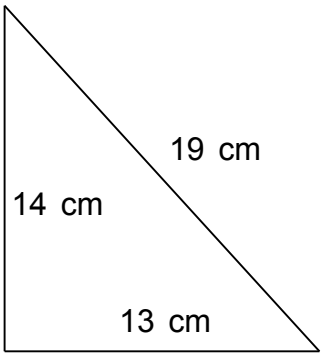

8)

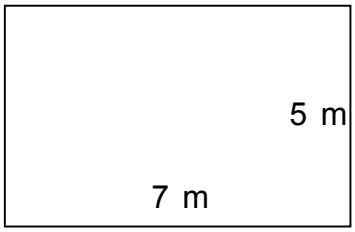

9)

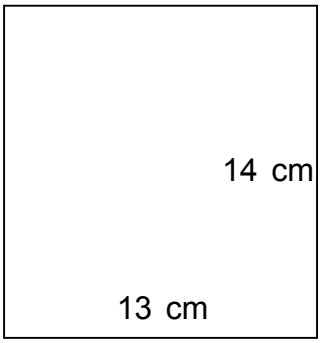

PROFESSOR PETE'S CLASSROOM

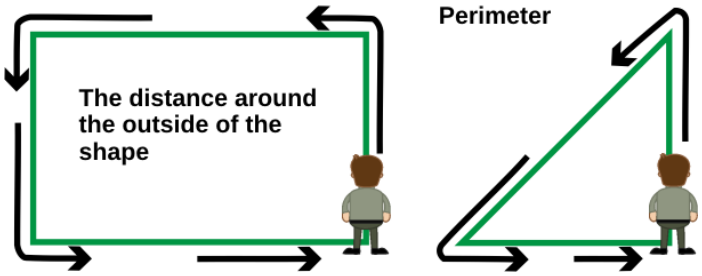

Find the perimeter. Be careful to use the correct units in your answer.

1)

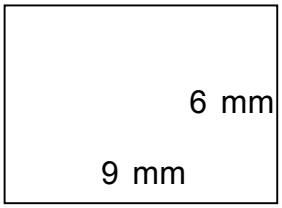

2)

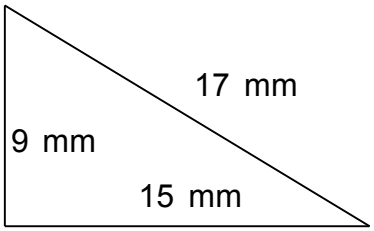

3)

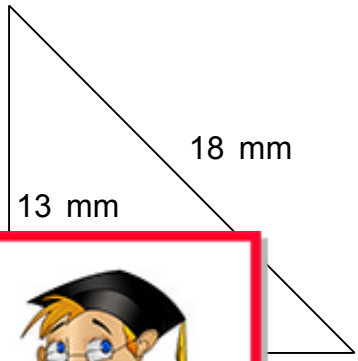

4)

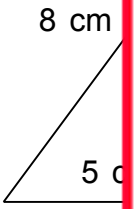

PROFESSOR PETE'S CLASSROOM

This is a

PREVIEW

Subscribe today for a whole year's access to ALL our worksheets and videos!

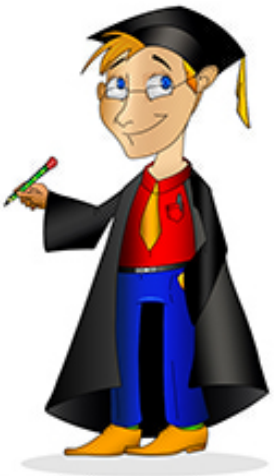

Already a subscriber? Log in to download the full version of this worksheet.

7)

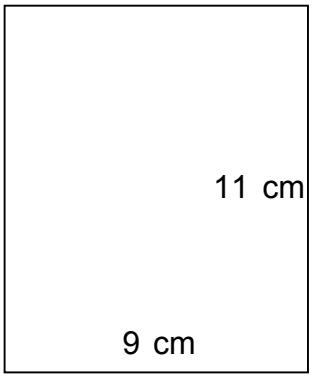

8)

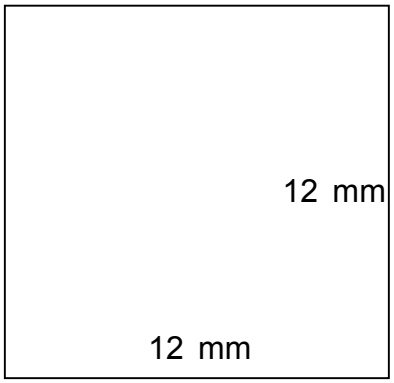

9)

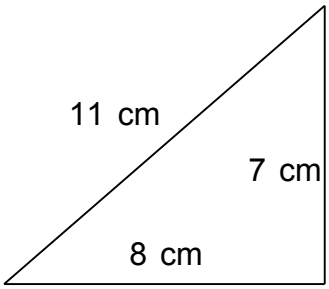

PROFESSOR PETE'S CLASSROOM

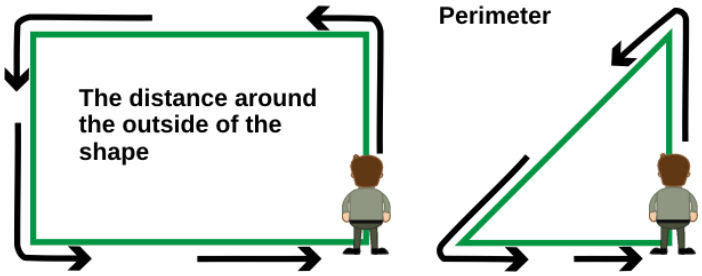

Find the perimeter. Be careful to use the correct units in your answer.

1) 9 m

2) 8 km

3) 12 m, 10 m

4) 5 km

14 m

12 m

7) 6 km, 4 km, 5 km

8) 17 m, 12 m, 12 m

9) 19 km, 16 km, 11 km

PROFESSOR PETE'S CLASSROOM

This is a

PREVIEW

Subscribe today for a whole year's access to ALL our worksheets and videos!

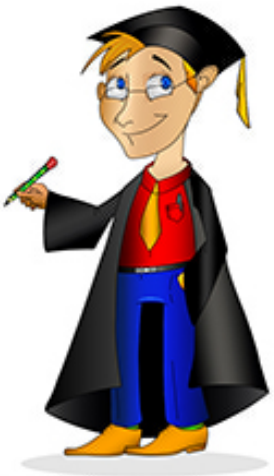

Already a subscriber? Log in to download the full version of this worksheet.