Rainbow Pairs to 10

Find the number on a number line. How many more hops to make 10?

6 and ___ makes 10

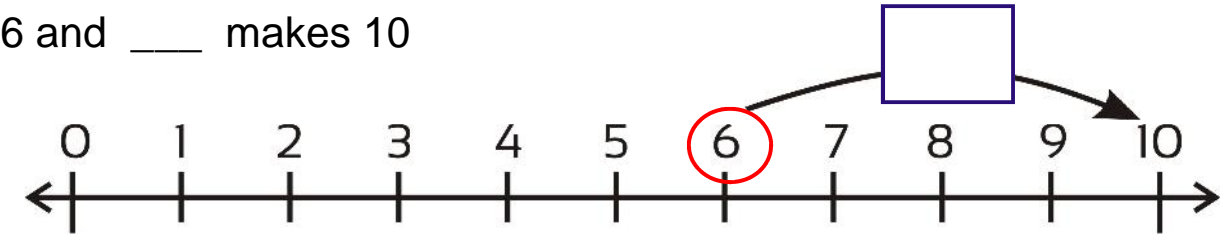

7 and ___ makes 10

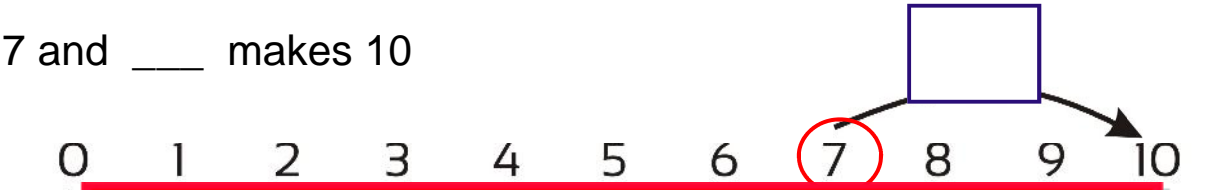

8 an

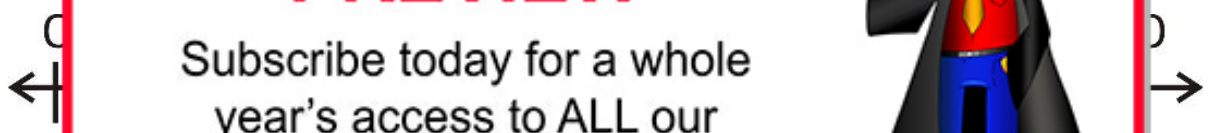

9 an

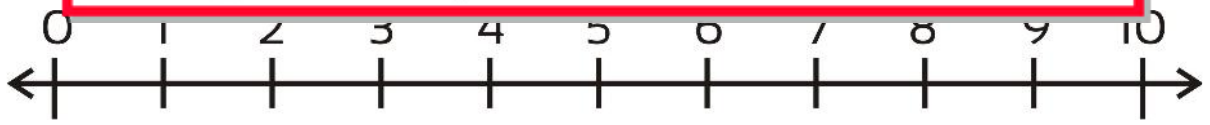

10 and ___ makes 10

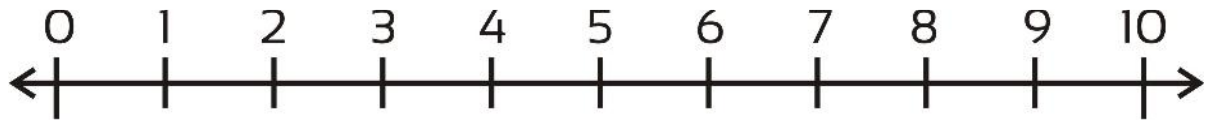

PROFESSOR PETE'S CLASSROOM

This is a

PREVIEW

Subscribe today for a whole year's access to ALL our worksheets and videos!

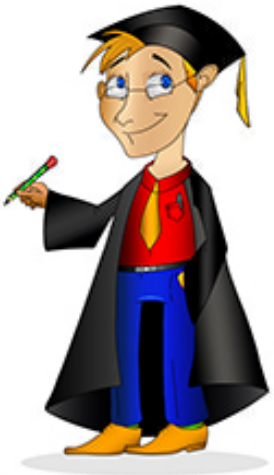

Already a subscriber? Log in to download the full version of this worksheet.

Rainbow Pairs to 10

Find the number on a number line. Count the hops to find how many more makes 10?

8 and ___ makes 10

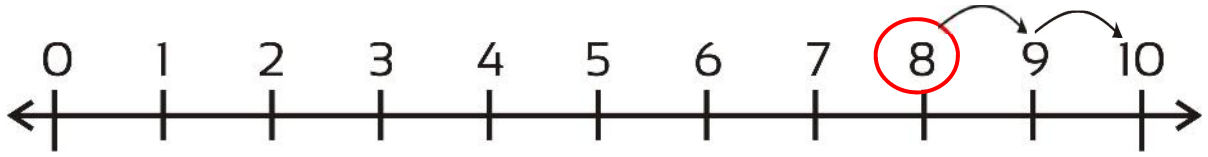

5 and ___ makes 10

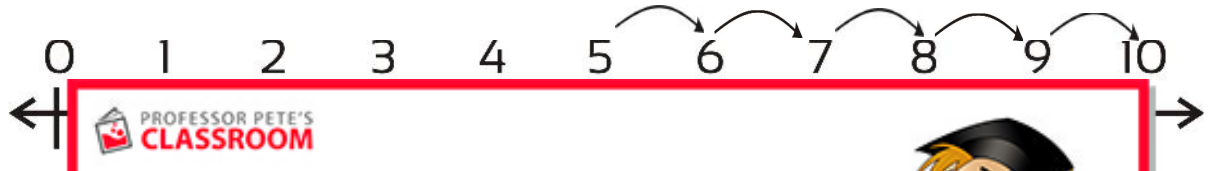

7 an

10 a

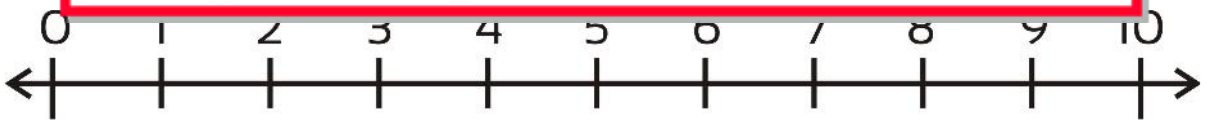

9 and ___ makes 10

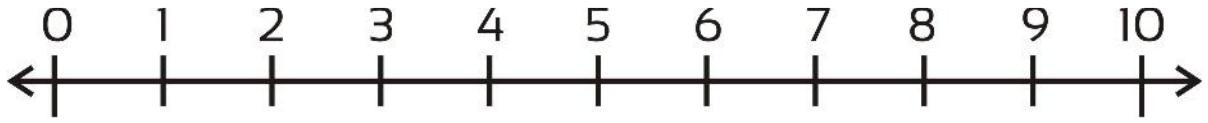

PROFESSOR PETE'S CLASSROOM

This is a

PREVIEW

Subscribe today for a whole year's access to ALL our worksheets and videos!

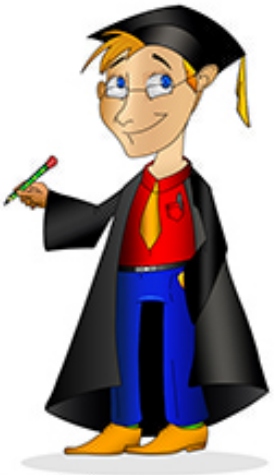

Already a subscriber? Log in to download the full version of this worksheet.

Rainbow Pairs to 10

Find the number on a number line. Draw and count the hops to make 10?

5 and ___ makes 10

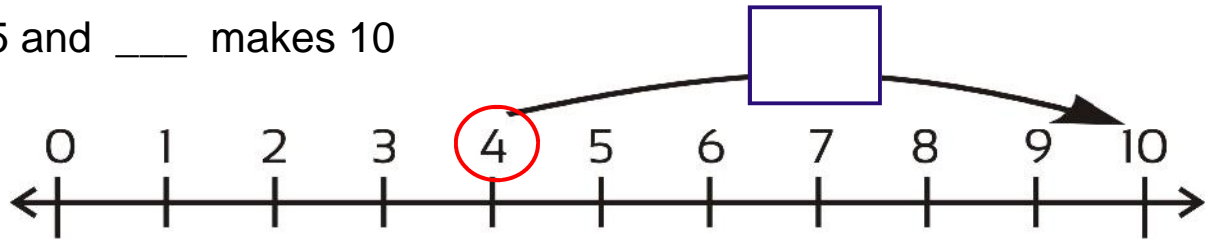

0 and ___ makes 10

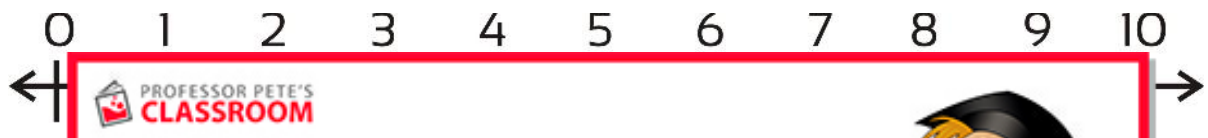

9 an

6 an

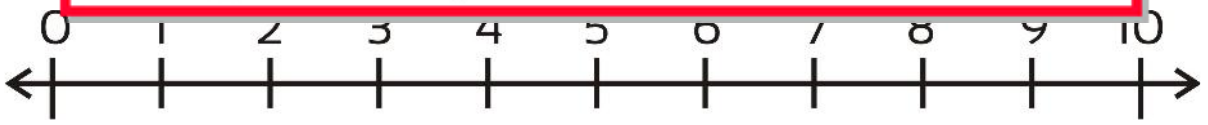

7 and ___ makes 10

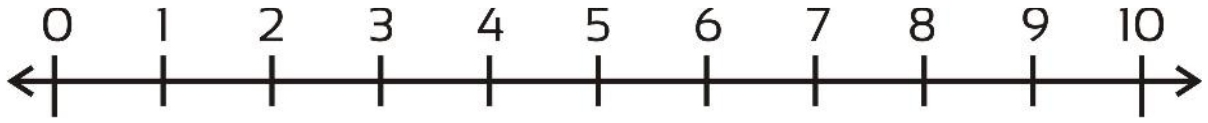

PROFESSOR PETE'S CLASSROOM

This is a

PREVIEW

Subscribe today for a whole year's access to ALL our worksheets and videos!

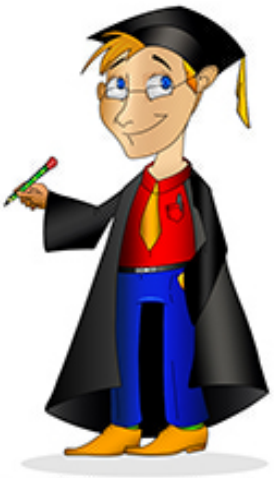

Already a subscriber? Log in to download the full version of this worksheet.