NAME: **Perimeter of Rectangles 2 [A]**

PROFESSOR PETE'S CLASSROOM

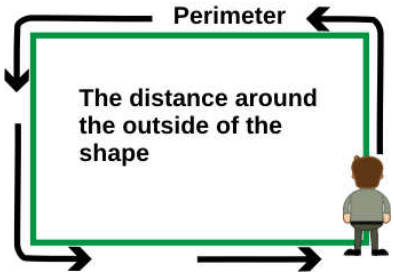

Find the perimeter. Be careful to use the correct units in your answer.

1) 10 m, 14 m

2) 9 cm

3) 7 cm, 10 cm

4) 7

10 cm

7) 8 m, 10 m

8) 6 cm, 10 cm

9) 9 m, 11 m

PROFESSOR PETE'S CLASSROOM

This is a

PREVIEW

Subscribe today for a whole year's access to ALL our worksheets and videos!

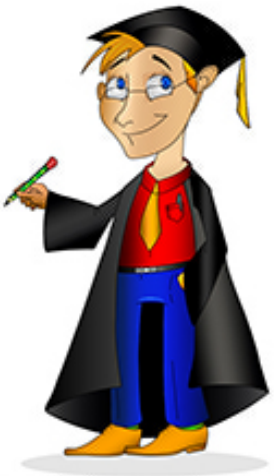

Already a subscriber? Log in to download the full version of this worksheet.

NAME: **Perimeter of Rectangles 2 [B]**

PROFESSOR PETE'S CLASSROOM

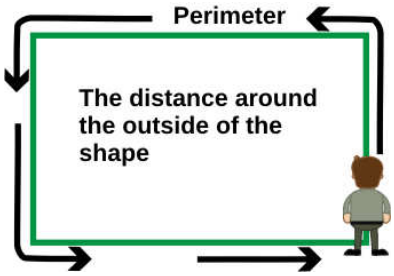

Find the perimeter. Be careful to use the correct units in your answer.

1) 14 cm

_____

2) 7 cm, 13 cm

3) 14 mm

_____

4) 6 mm

_____

17 cm, 17 cm

_____

7) 10 mm, 10 mm

_____

8) 9 mm, 10 mm

_____

9) 7 cm, 6 cm

_____

PROFESSOR PETE'S CLASSROOM

This is a

PREVIEW

Subscribe today for a whole year's access to ALL our worksheets and videos!

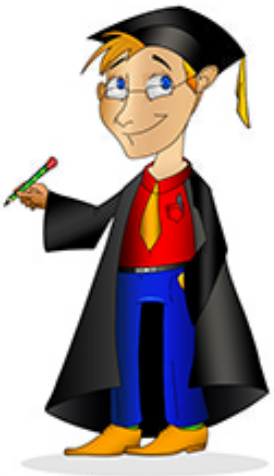

Already a subscriber? Log in to download the full version of this worksheet.

NAME: **Perimeter of Rectangles 2 [C]**

PROFESSOR PETE'S CLASSROOM

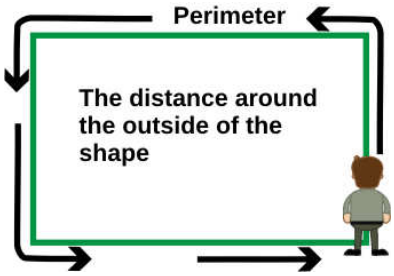

Find the perimeter. Be careful to use the correct units in your answer.

1) 1.4 km, 2.2 km

_____

2) 2.5 m

3) 1.2 m

_____

4) 1.

_____

km

2.1 km

_____

7) 0.9 km, 1.1 km

_____

8) 1.1 km, 1.2 km

_____

9) 2.6 km, 2.1 km

_____

PROFESSOR PETE'S CLASSROOM

This is a

PREVIEW

Subscribe today for a whole year's access to ALL our worksheets and videos!

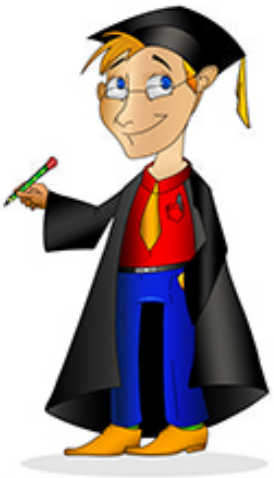

Already a subscriber? Log in to download the full version of this worksheet.